Longer / Shorter

Grade 1 Measurement Worksheet

Look at the pictures in the boxes. Answer the question by circling the correct picture.

Which is longer?	Which is shorter?
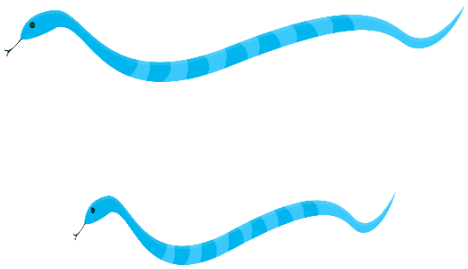	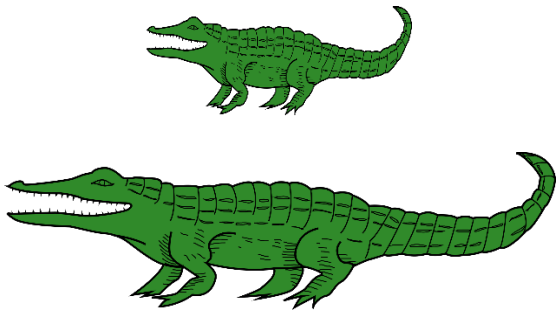
Which has shorter ears?	**Which has longer legs?**
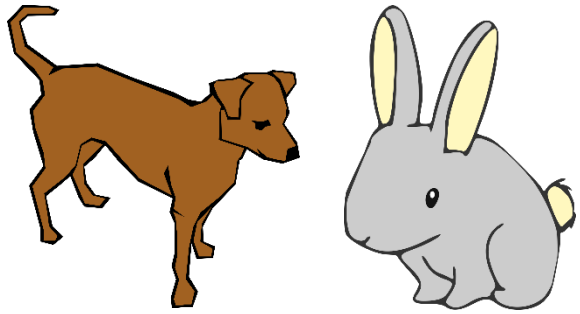	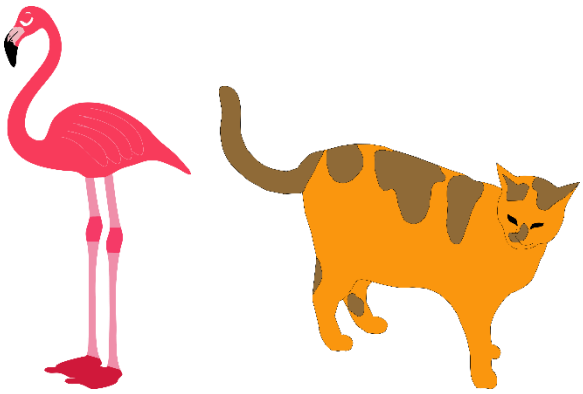
Which has a longer tail?	**Which has a longer neck?**
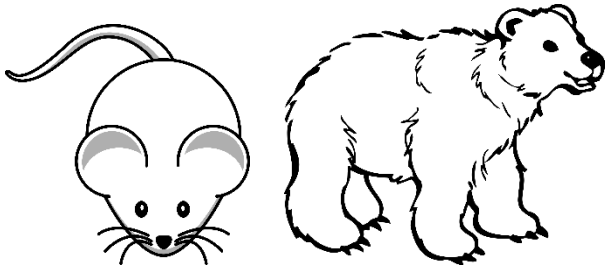	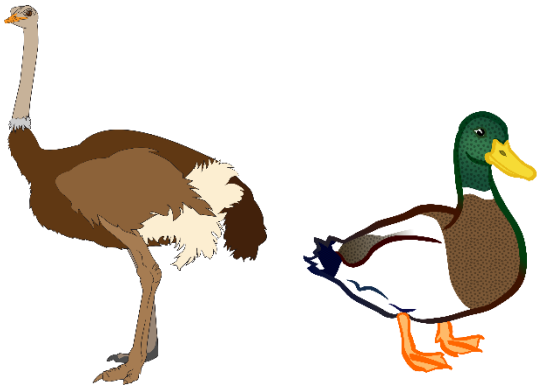

Answers

Which is longer?	Which is shorter?
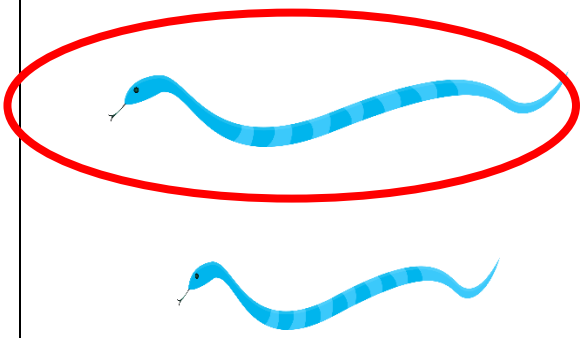	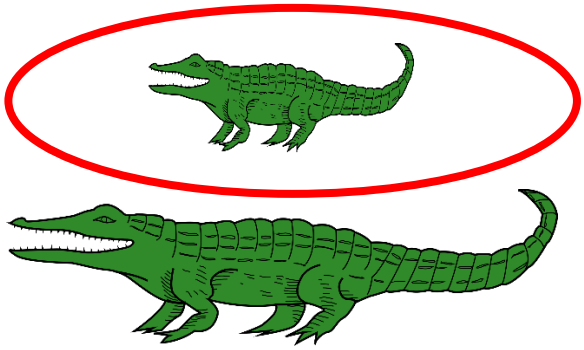
Which has shorter ears?	**Which has longer legs?**
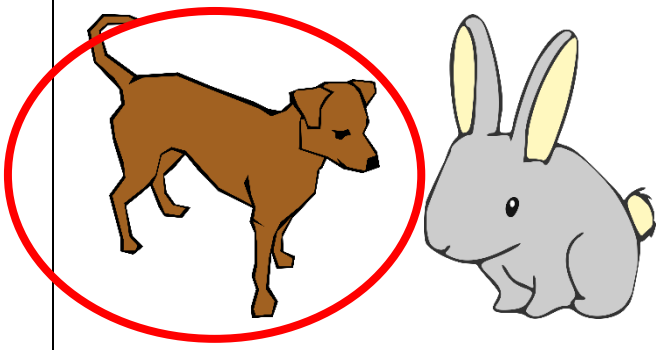	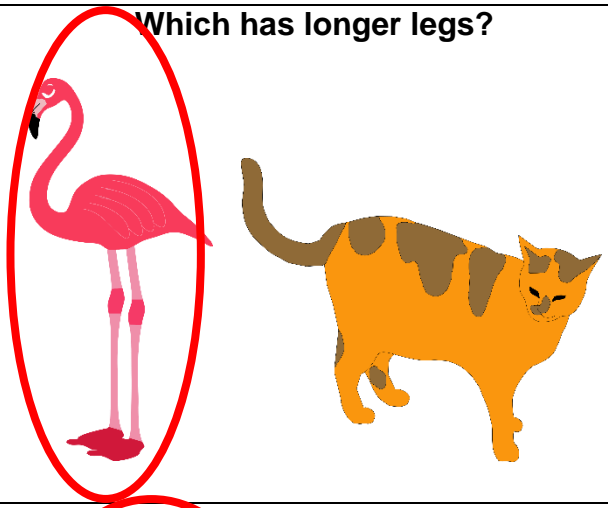
Which has a longer tail?	**Which has a longer neck?**
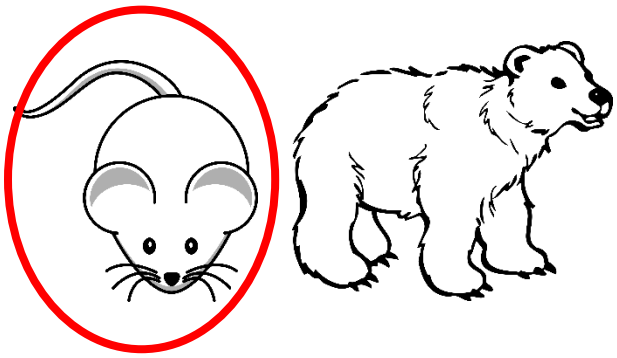	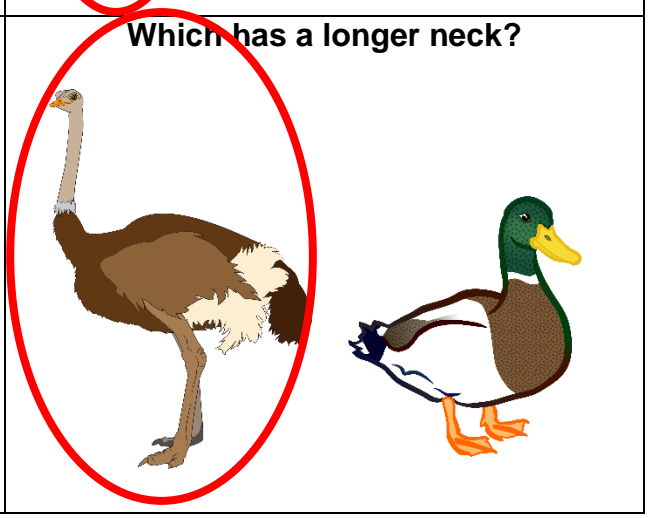